Open Share Copy link Print Download Delete ··· Previous 2 of 3 Next

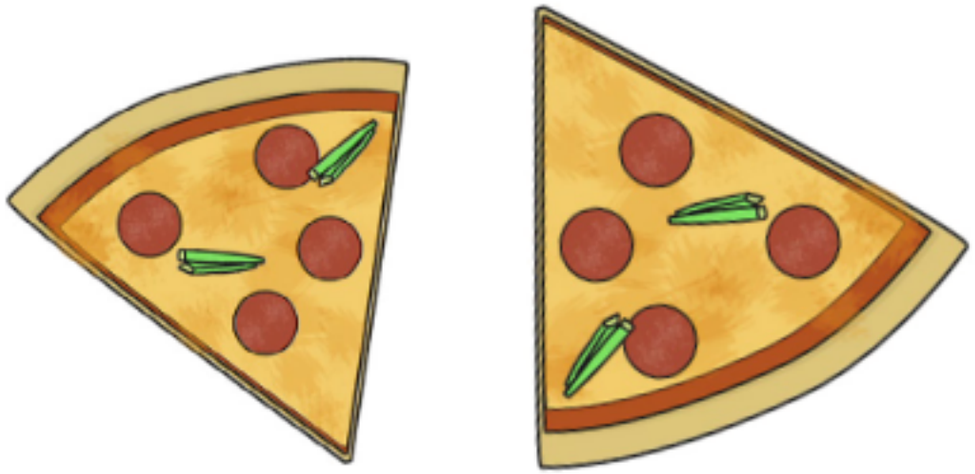

If you have 8 slices of pizza and 5 slices are eaten, how many slices would you have left?

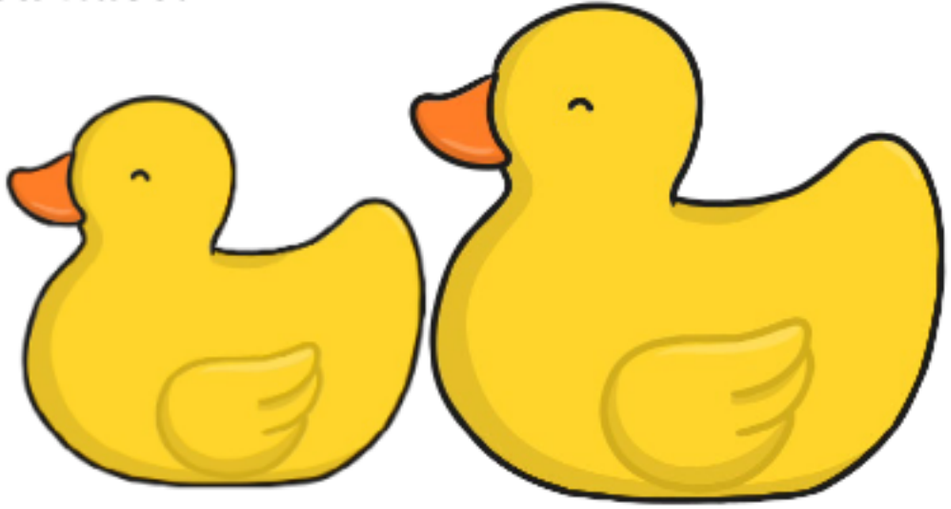

If you have 3 rubber ducks and are given another 4, how many rubber ducks would you have?

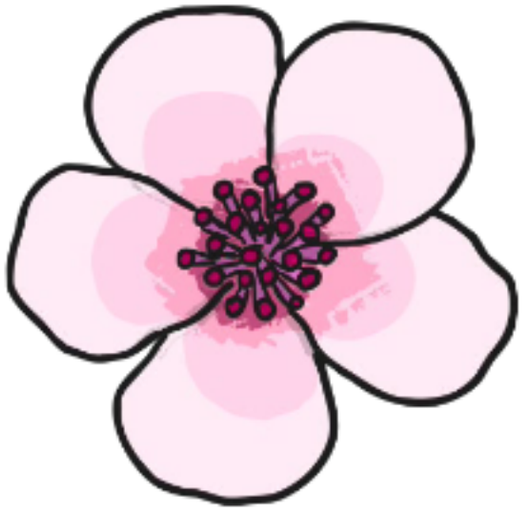

If you have 6 flowers and give 2 of them away, how many would you have left?

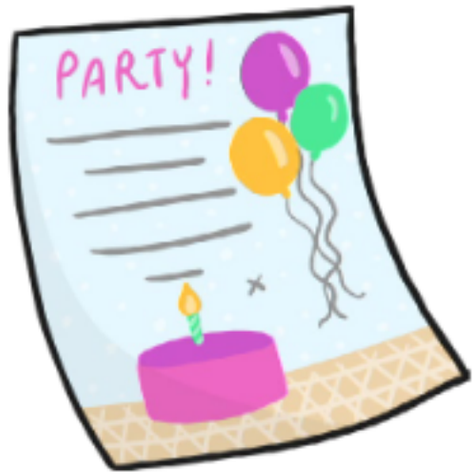

If you invite 10 people to a party and 3 of them say they can't come, how many people will be at the party?